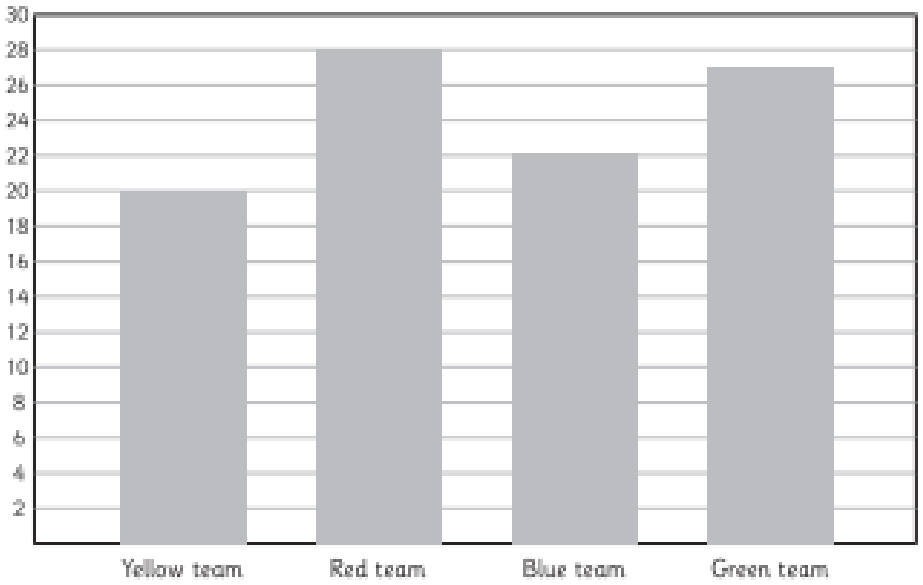

Yellow team	𝍸 𝍸 𝍸 𝍸
Red team	𝍸 𝍸 𝍸 𝍸 𝍸 𝍷
Blue team	𝍸 𝍸 𝍸 𝍸 𝍷
Green team	𝍸 𝍸 𝍸 𝍸 𝍸

1 mark for each correct tally.

7
4
3
5

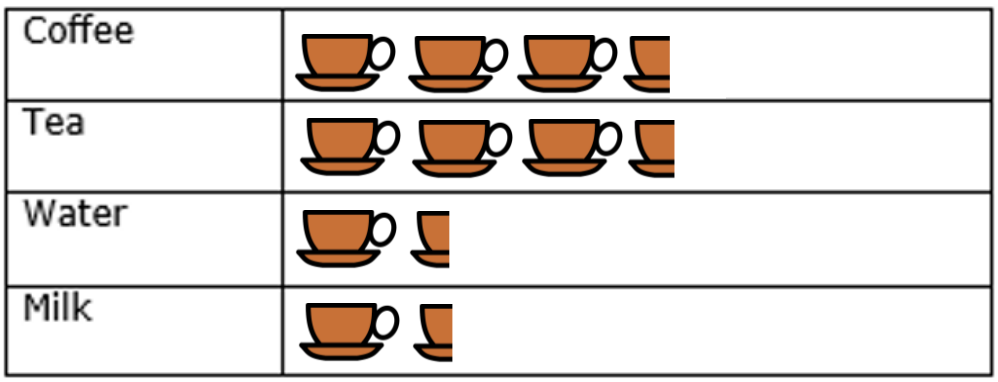

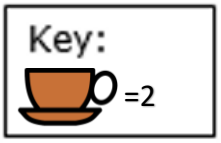

Number of:

Coffee – 7

Tea – 7

Water – 3

Milk – 3

Suitable pictogram using either r the key as 1 or 2 eg.

1. The table shows pupils favourite subject in year 7. Complete the missing information in the pictogram.

Favourite Subject	Pictogram	Frequency
Maths		8
English		10
Science		16
Art		12
PE		14

Key: = 4 people

2.

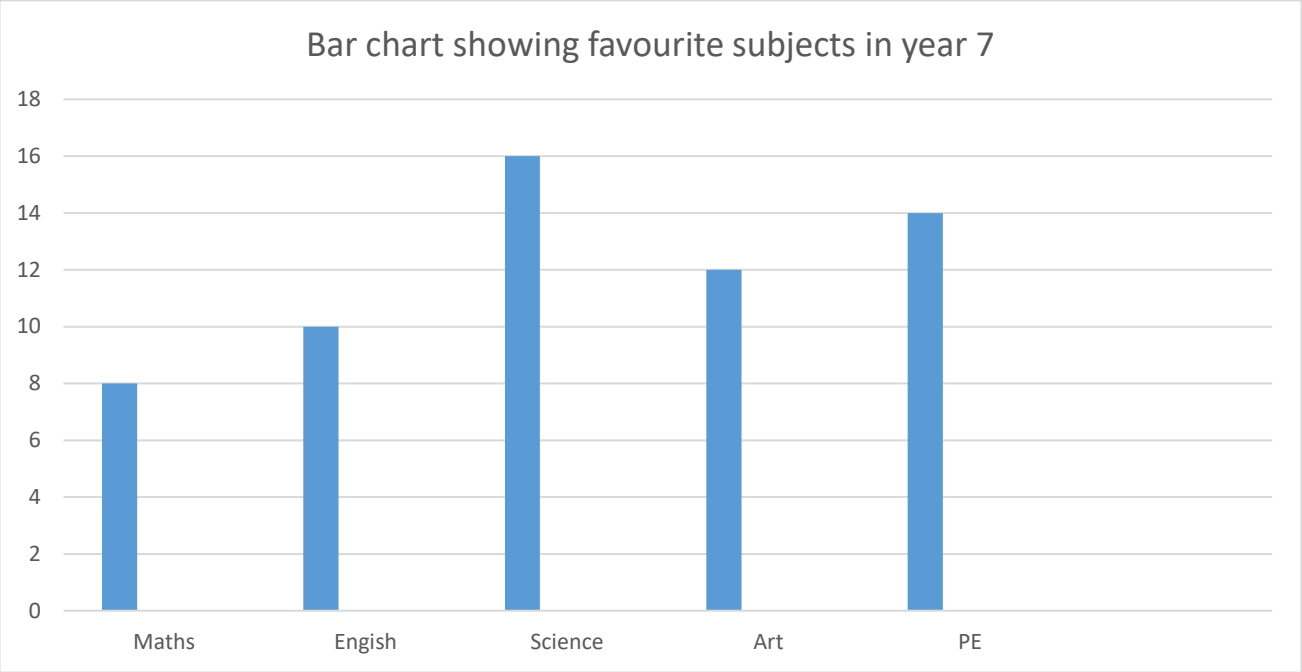

The table shows pupils favourite pet animal in year 7. Complete the missing information in the tally chart.

Favourite Animal	Tally	Frequency
Dog	𝍸 II	7
Cat	𝍸 𝍸	10
Rabbit	IIII	4
Hamster	𝍸 𝍸 III	13
Other	𝍸 I	6

b) Which subject was most popular? Science

c) Work out the difference between PE and Maths 6

r the key as 1 or 2 eg.