1) What mass is shown on the scales?

2) Mark the same mass on these scales.

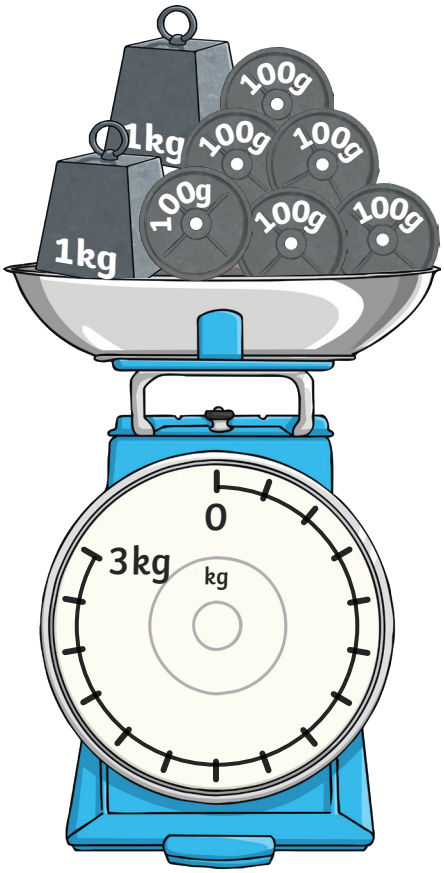

Mass: _____.

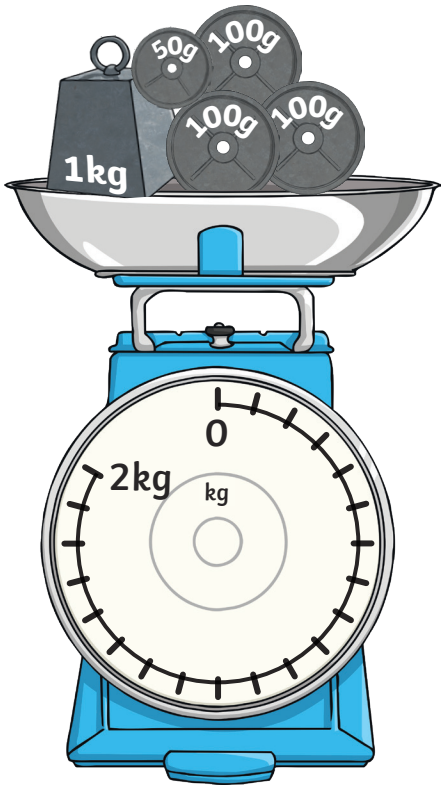

Mass: _____.

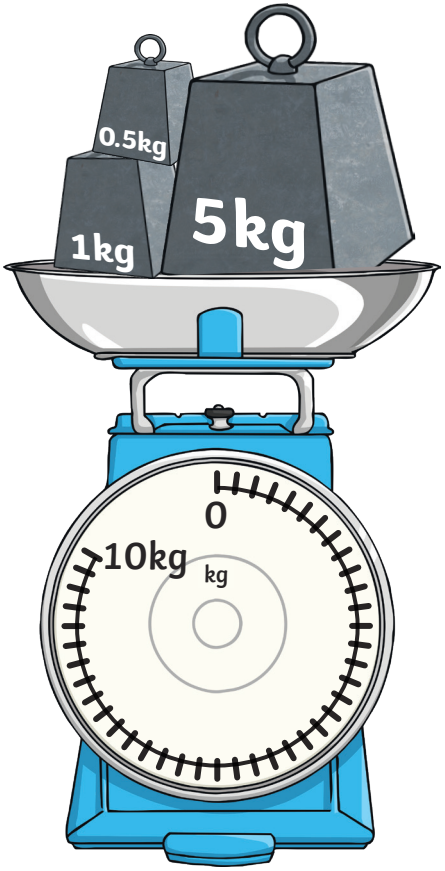

Mass: _____.

1)

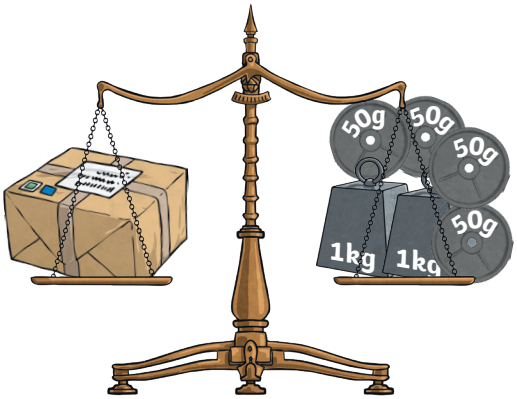

Jamil has used weights to balance the scales.

What is the mass of Jamil's parcel?

_____.

What is the mass of each parcel?
Mark the mass on the scales.

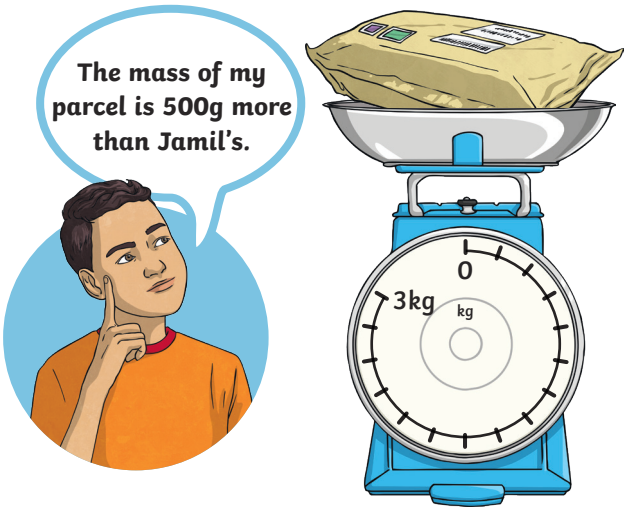

_____.

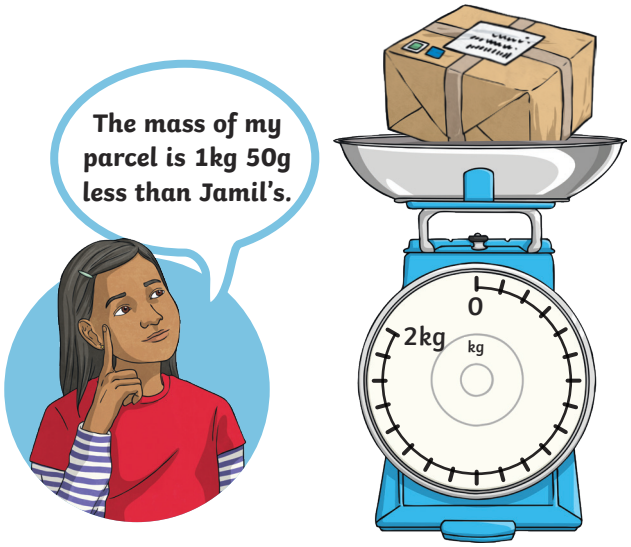

_____.

2)

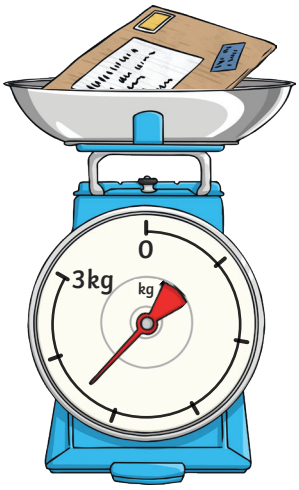

Aleesha measures the mass of her parcel.
She says that her parcel has the same mass as Jamil's.
Jamil thinks this is not correct.

Who is right? Explain your answer.

_____

_____

_____

1)

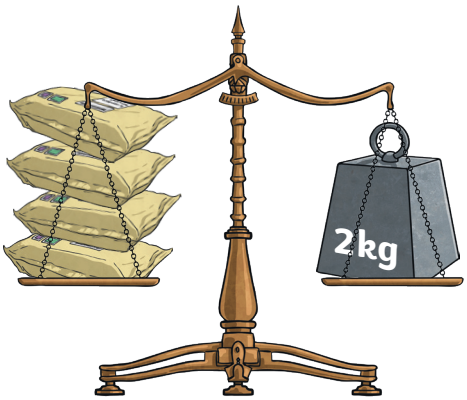

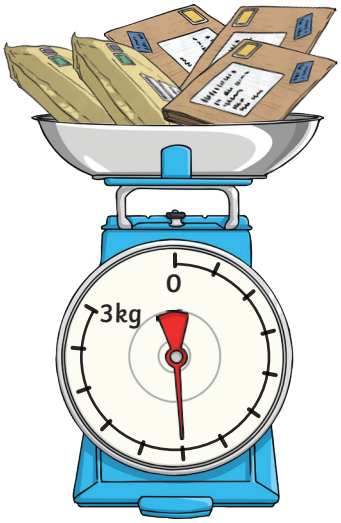

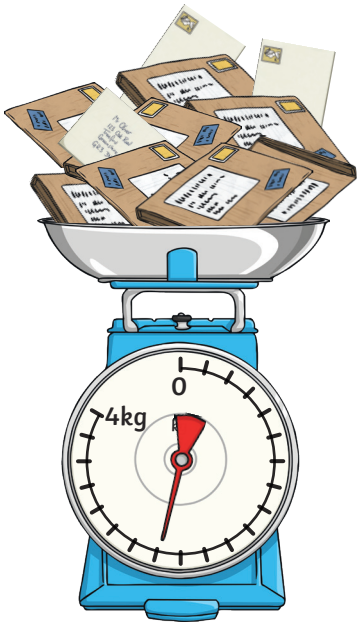

Use the information shown to work out the mass of each item.

1 parcel	
1 large letter	
1 small letter	

Now, have a go at creating your own maths problem like this.