Shade one third of these shapes.

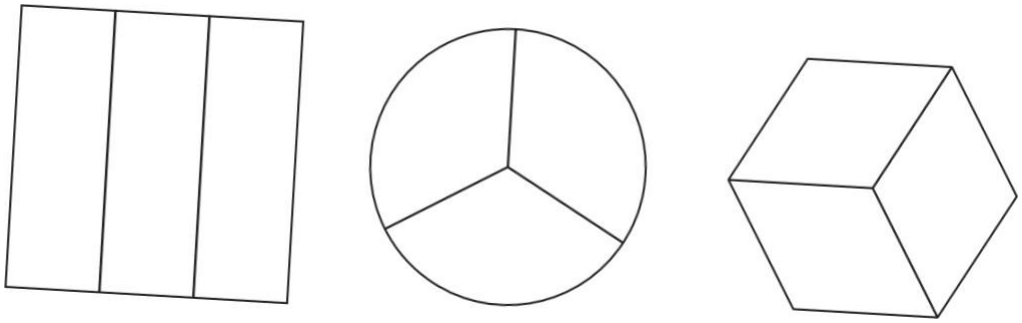

Shade one third of these shapes.

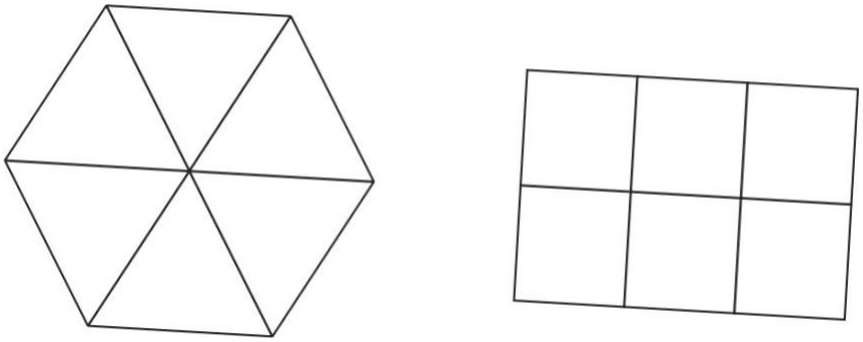

Find two ways to shade one third of this shape.

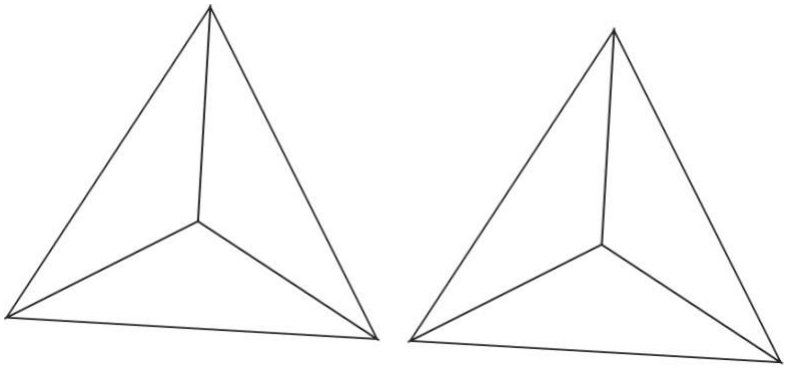

Shade three quarters of these shapes. You may need a ruler.

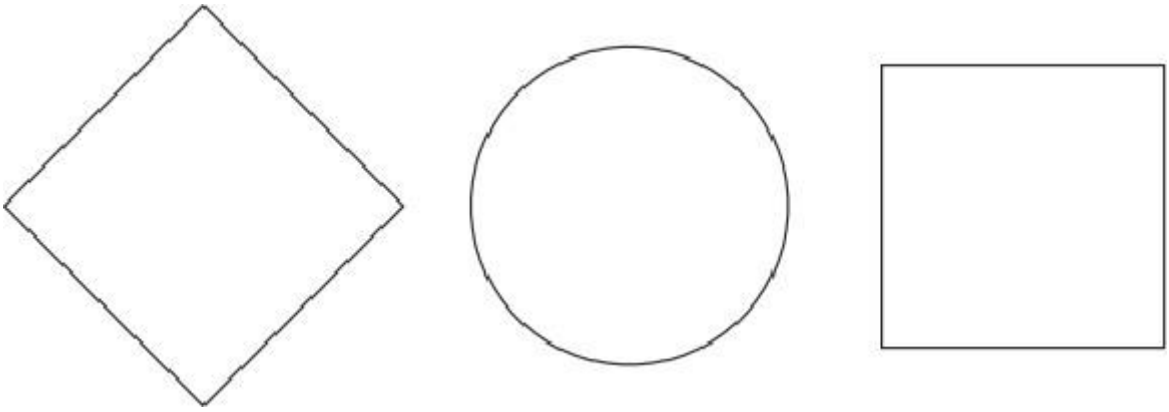

Find two ways to shade three quarter of this shape.

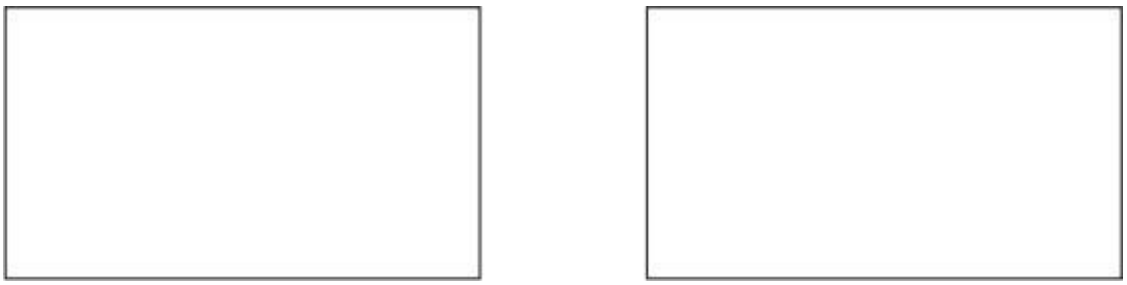

Shade three-quarters of these shapes.

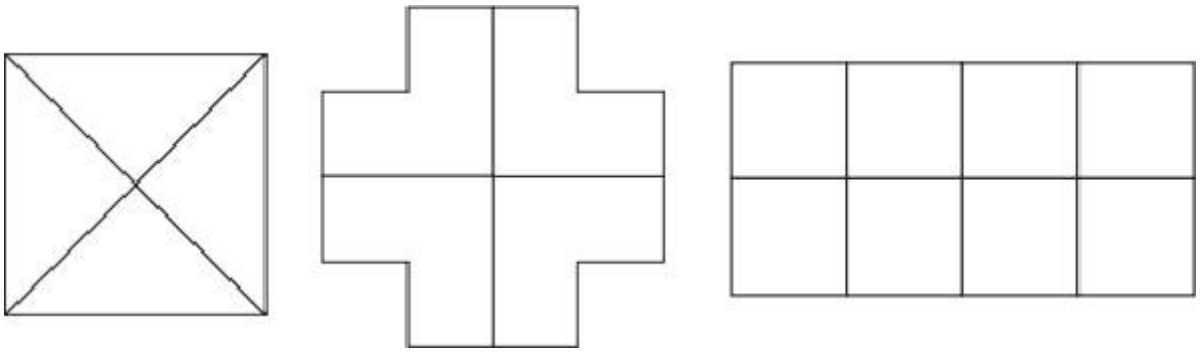