Question 1

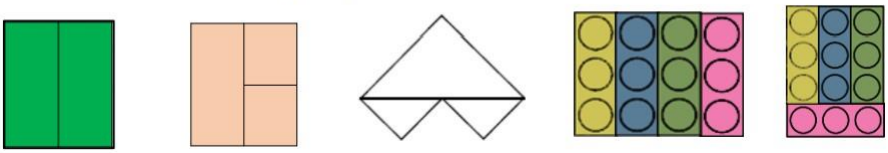

Look at the representations. Decide which show equal parts and which show unequal parts.

Question 2

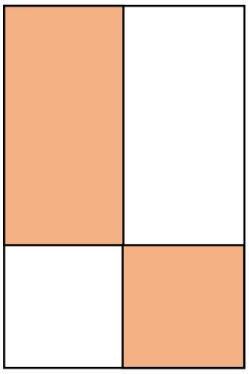

Rosie says the shaded part of the shape does not show a half because there are four parts, not two equal parts.

Do you agree? Explain why.

Question 3

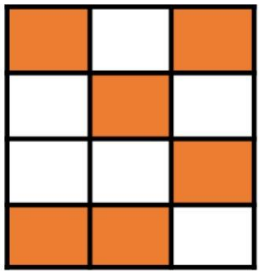

Dora is asked to shade half of her shape.
This is what she shades.

Is she correct? Explain why.

Question 4

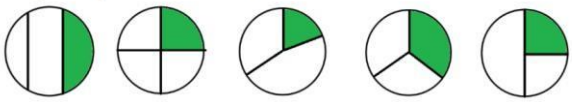

Which shapes represent one third?

Explain why the other circles do not represent one third.

_____

(Q5 has been removed)

Question 6

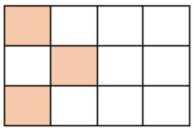

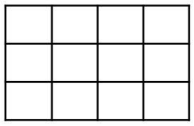

True or False?

This shows $\frac{1}{4}$

Can you shade the same shape so that it shows $\frac{1}{3}$?

_____

Question 7

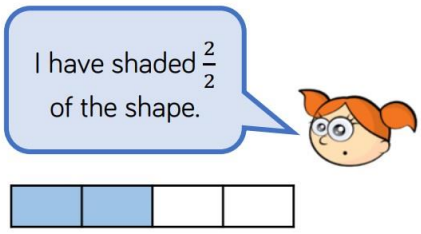

Alex says,

What mistake might Alex have made?

_____