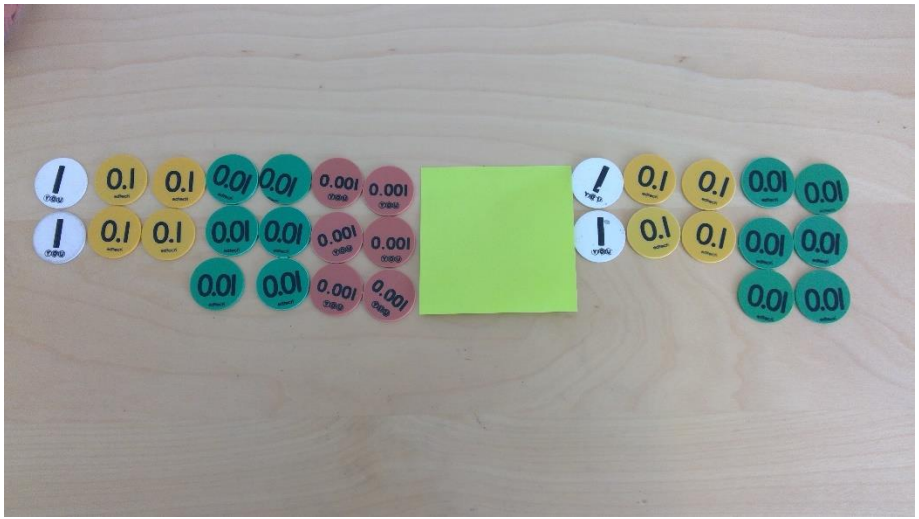

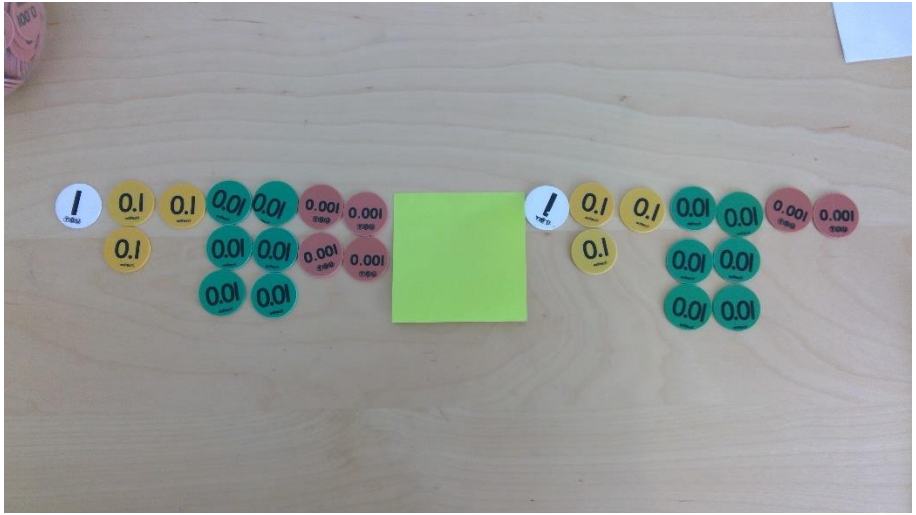

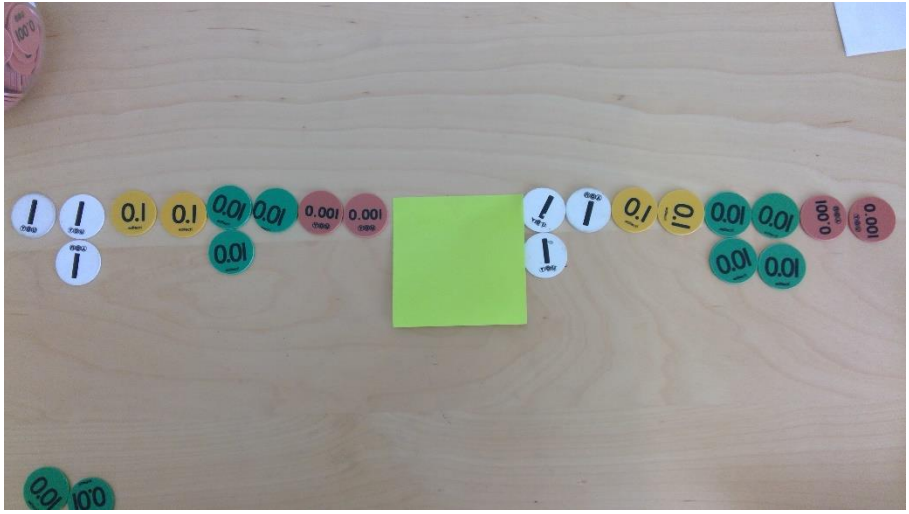

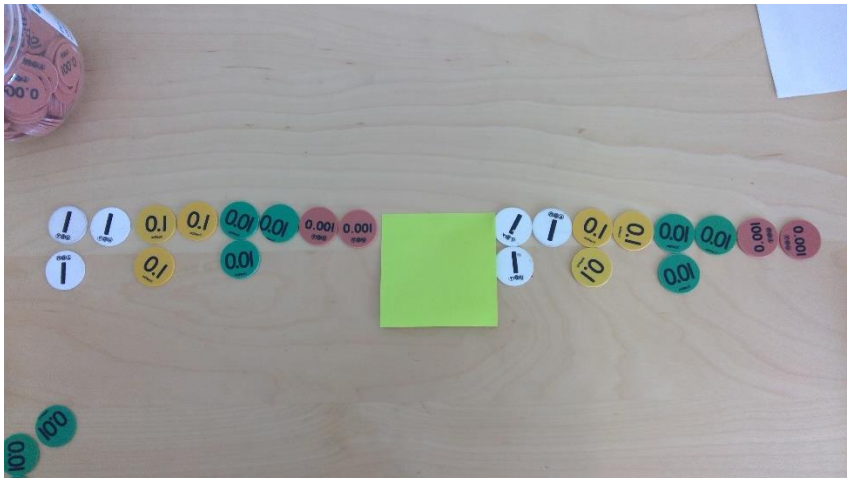

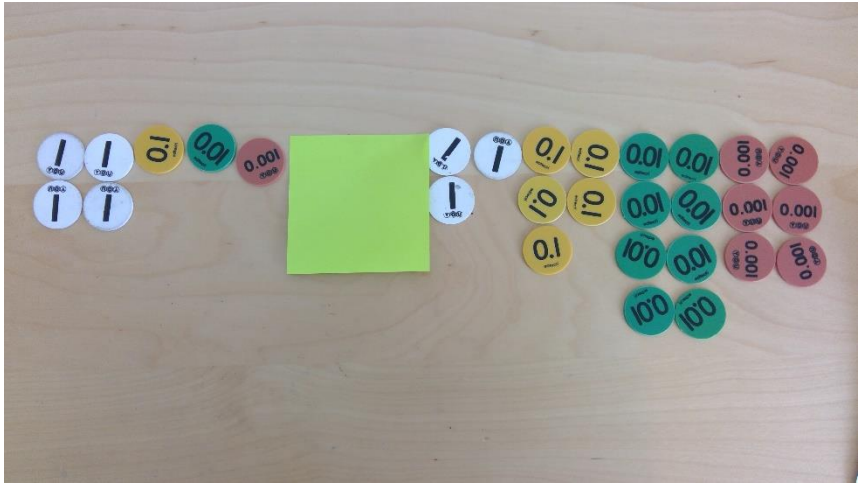

Use <,> or = to make the statements correct. Q.1-5= green

Use <,> or = to make the statements correct

6) 3.115 ☐ 3.135

7) 13.143 ☐ 1.314

8) 1.003 ☐ 1.3

9) 3.143 ☐ 3.134

10) 13.33 ÷ 10 ☐ 1.333

Write these numbers in descending order

11) 0.123 0.321 0.231 0.103

12) 2.3 2.33 2.03 2.0003

12) 3.2km 3.21km 3.212km 3202m

13) 0.5l 1.1l 3400ml 525ml

14) 65.394 65.309 63.999 65.493

Challenge

I have put some numbers in ascending order. What number could go in the gap?

3.015

$3\frac{51}{1000}$

$\boxed{}$

3.105

$3\frac{51}{100}$